Ladybird Halving to 20

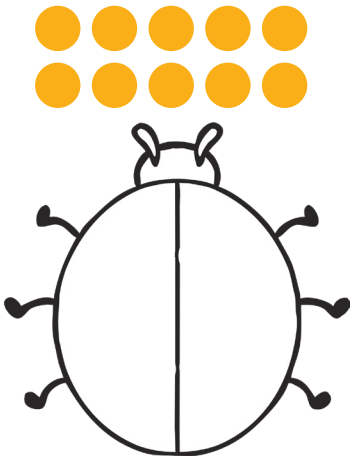

Half of 10 is _____

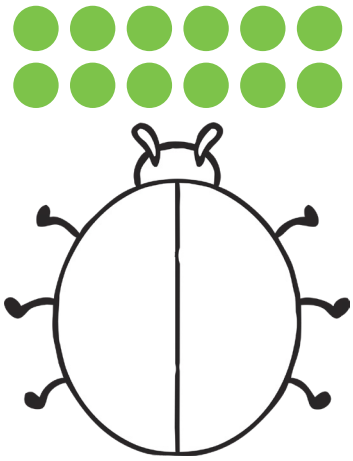

Half of 12 is _____

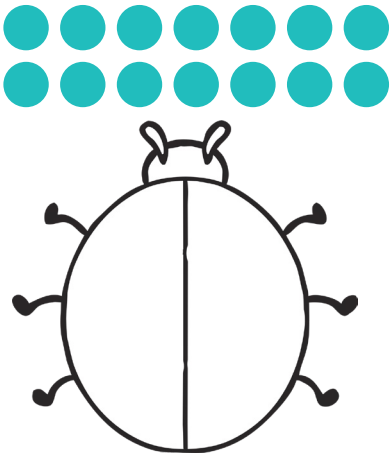

Half of 14 is _____

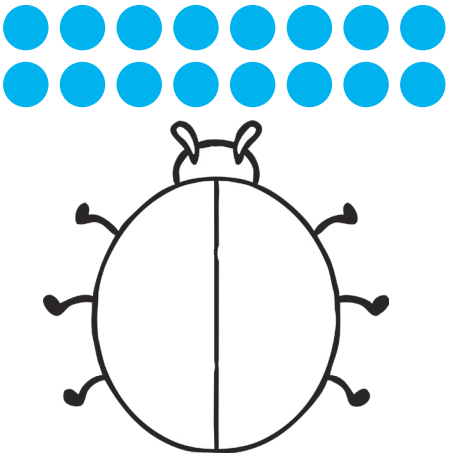

Half of 16 is _____

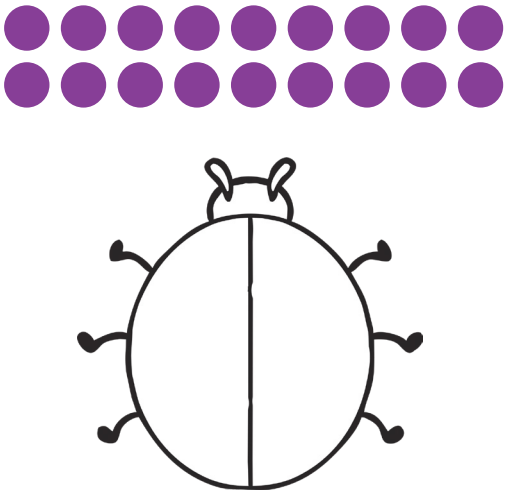

Half of 18 is _____

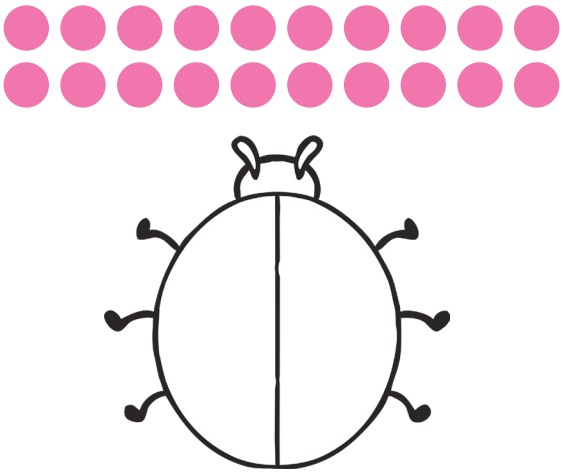

Half of 20 is _____

Ladybird Halving to 20

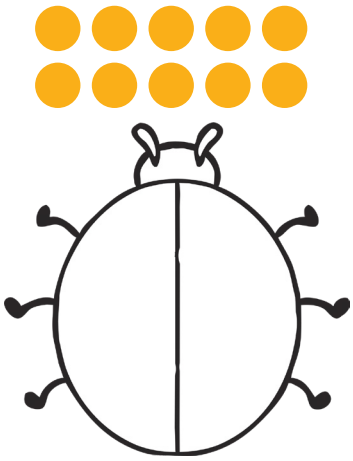

Half is _____

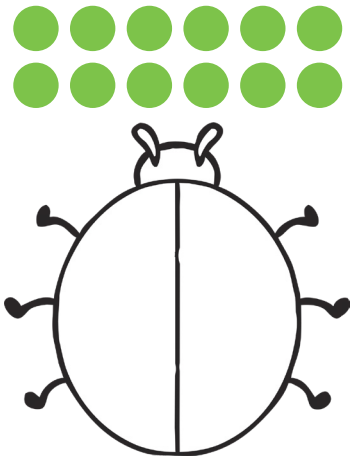

Half is _____

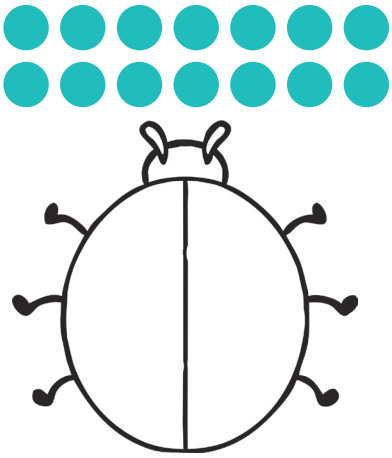

Half is _____

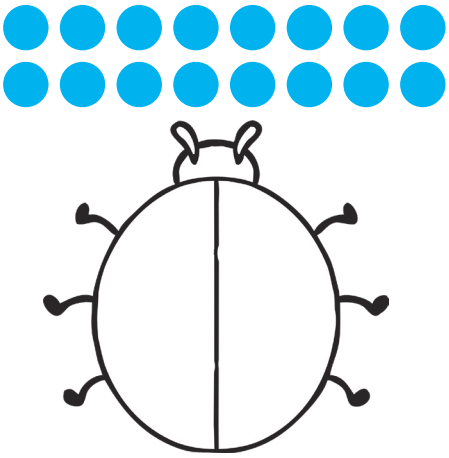

Half is _____

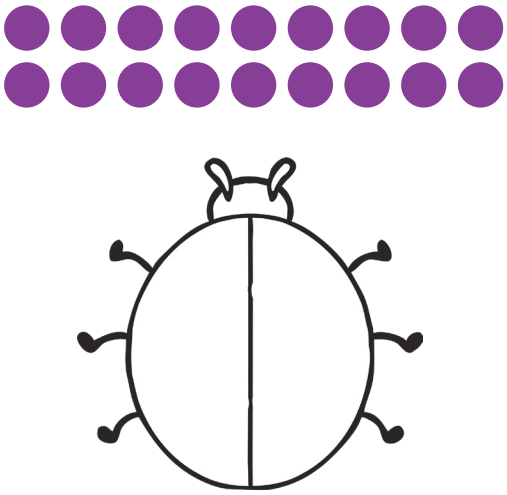

Half is _____

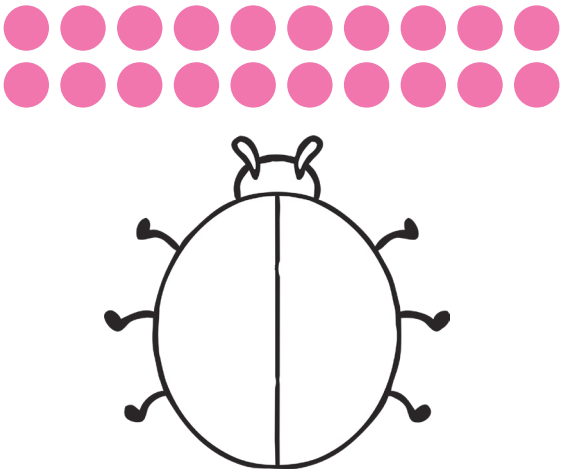

Half is _____

Ladybird Halving to 20

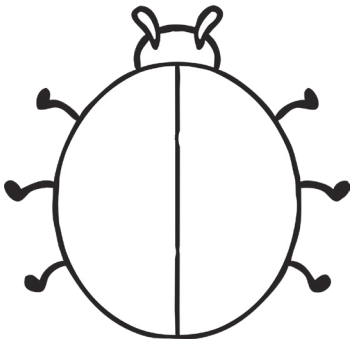

Half of 10 is _____

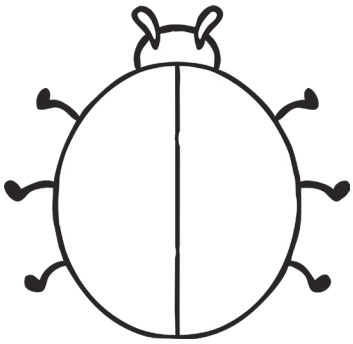

Half of 12 is _____

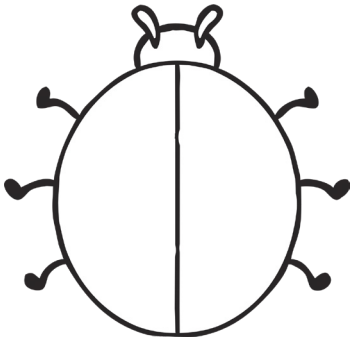

Half of 14 is _____

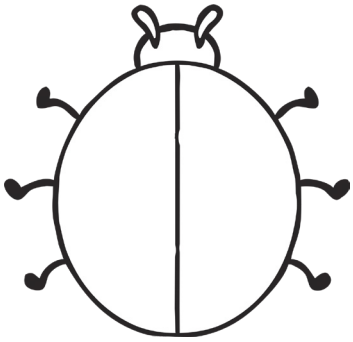

Half of 16 is _____

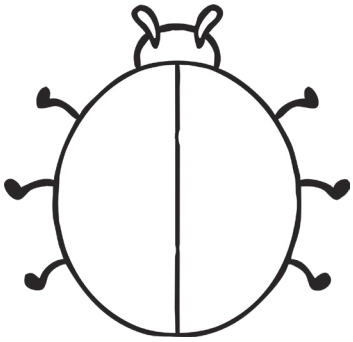

Half of 18 is _____

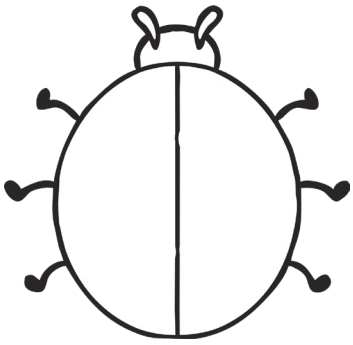

Half of 20 is _____